Name : _____ Score : _____

Teacher : _____ Date : _____

Single Line Graph Comprehension

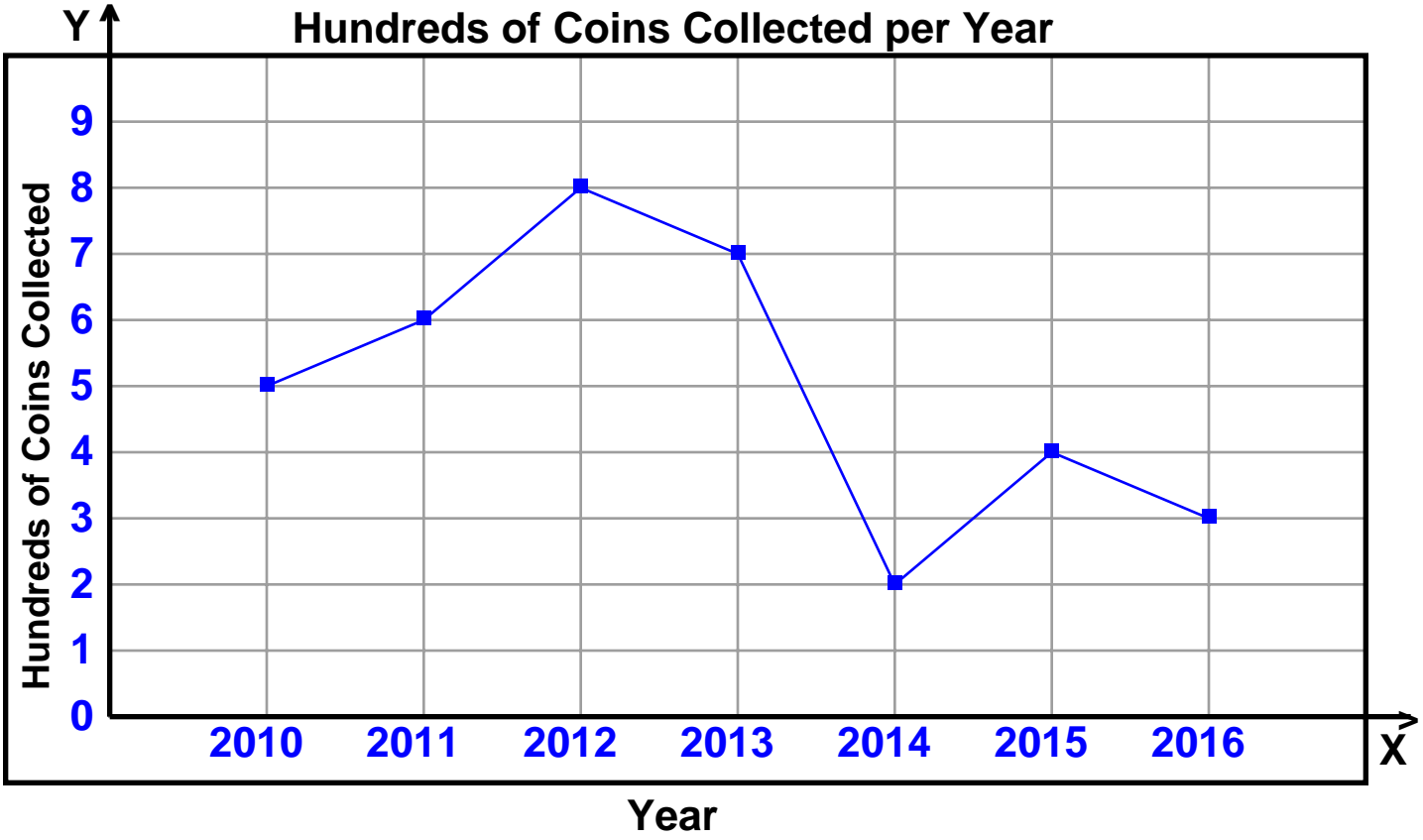

Graph the given information as a line graph.

How many coins were collected in 2015 and 2013 combined? _____

How many more coins were collected in 2012 than in 2014? _____

How many coins were collected in 2011, 2010, and 2014? _____

In 2017, three times the number coins were collected than from 2010-2016. How many coins were collected in 2017? _____

Were more coins collected in 2010 or in 2013? _____

Math-Aids.Com
Graph Worksheets

Name : _____ Score : _____

Teacher : _____ Date : _____

Single Line Graph Comprehension

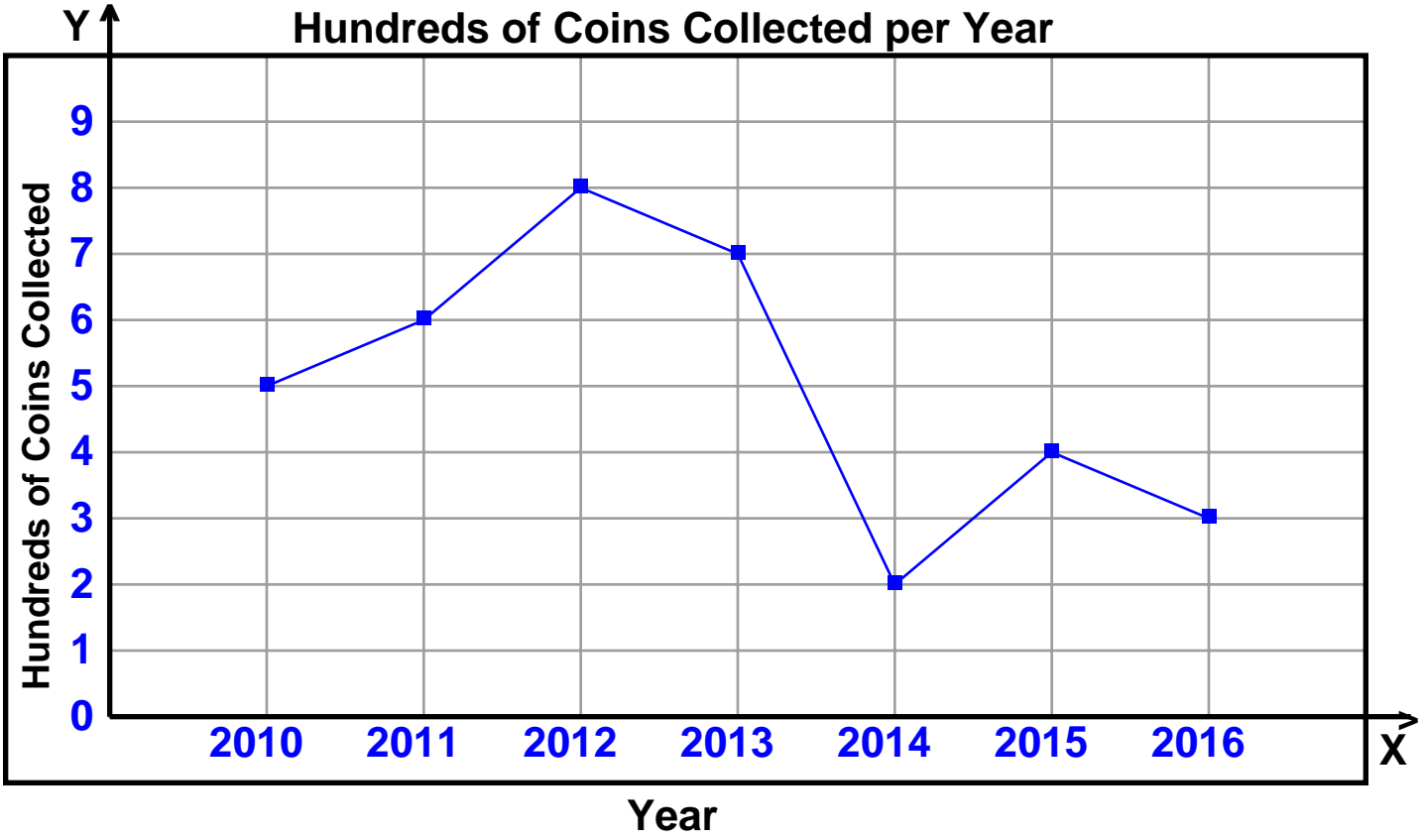

Graph the given information as a line graph.

How many coins were collected in 2015 and 2013 combined? 1100

How many more coins were collected in 2012 than in 2014? 600

How many coins were collected in 2011, 2010, and 2014? 1300

In 2017, three times the number coins were collected than from 2010-2016. How many coins were collected in 2017? 10500

Were more coins collected in 2010 or in 2013? 2013

Math-Aids.Com
Graph Worksheets