Name : _____ Score : _____

Teacher : _____ Date : _____

Reading Bar Graphs

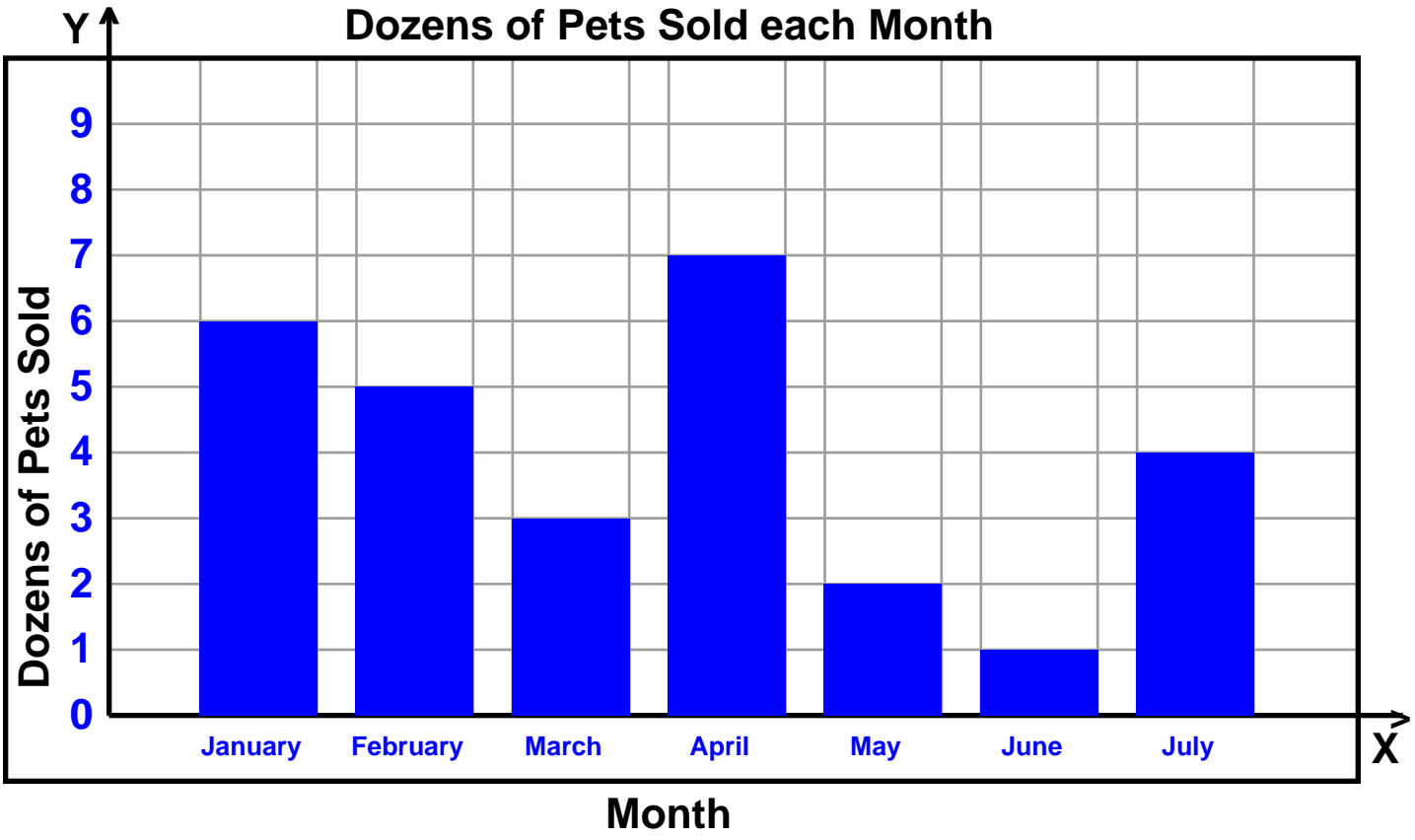

Answer the following questions based off the bar graph.

How many pets were sold in February and January combined? _____

How many more pets were sold in April than in June? _____

How many pets were sold in May, April, and March? _____

In August, twice the number of pets were sold than in July. How many pets were sold in August? _____

Were more pets sold in January or in April? _____

Math-Aids.Com
Graph Worksheets

Name : _____ Score : _____

Teacher : _____ Date : _____

Reading Bar Graphs

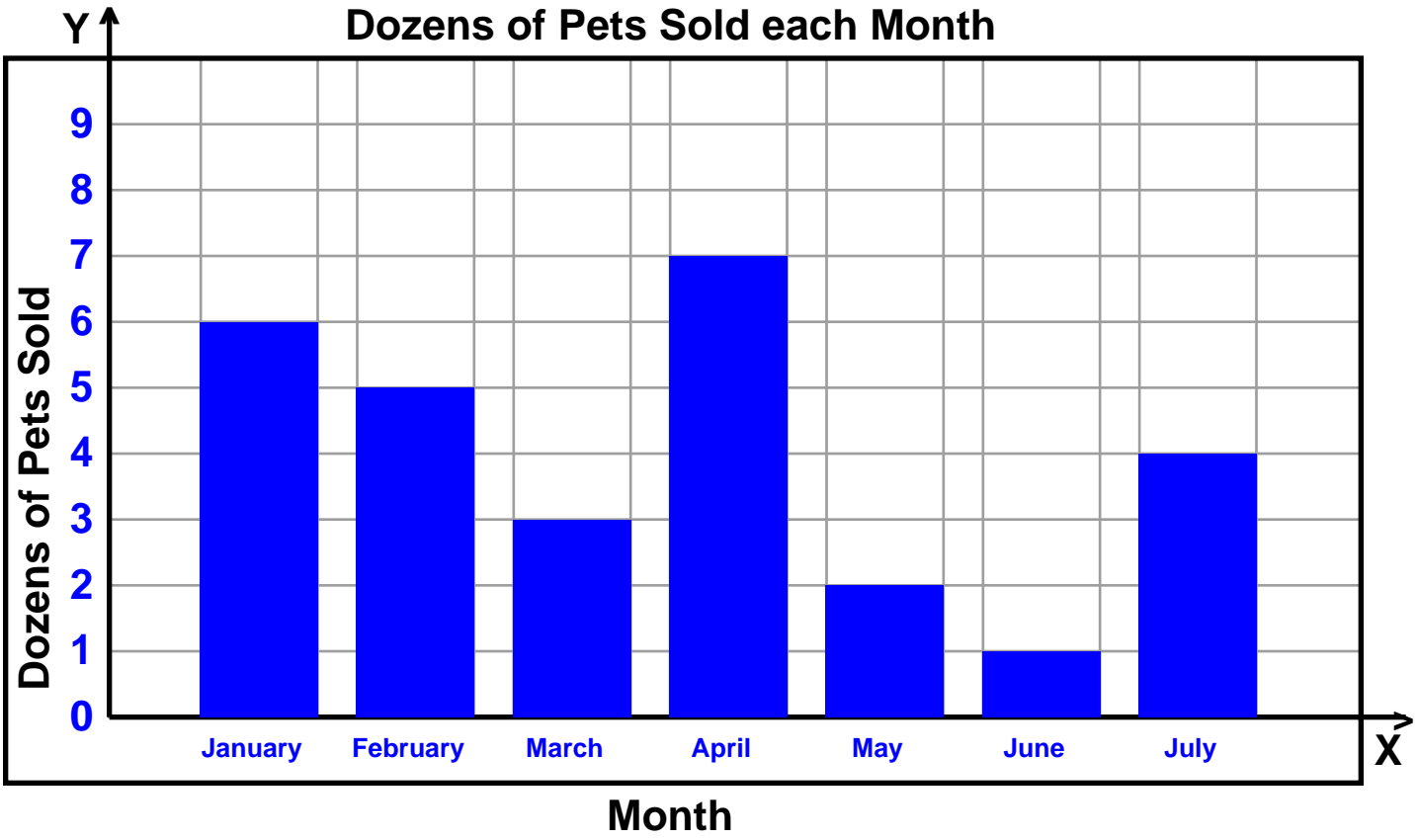

Answer the following questions based off the bar graph.

How many pets were sold in February and January combined? 132

How many more pets were sold in April than in June? 72

How many pets were sold in May, April, and March? 144

In August, twice the number of pets were sold than in July. How many pets were sold in August? 96

Were more pets sold in January or in April? April

Math-Aids.Com
Graph Worksheets